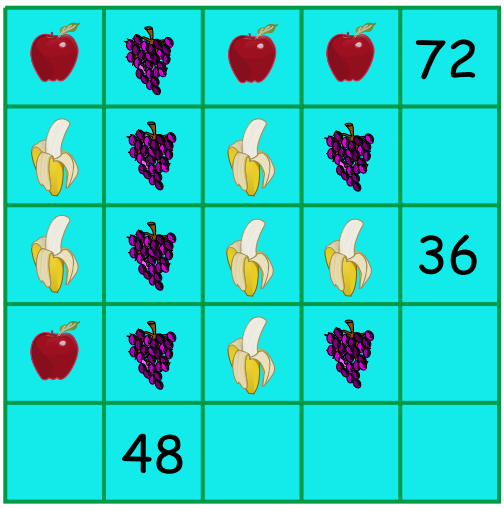

Fill the Empty Squares with the
Sum of each row or column.

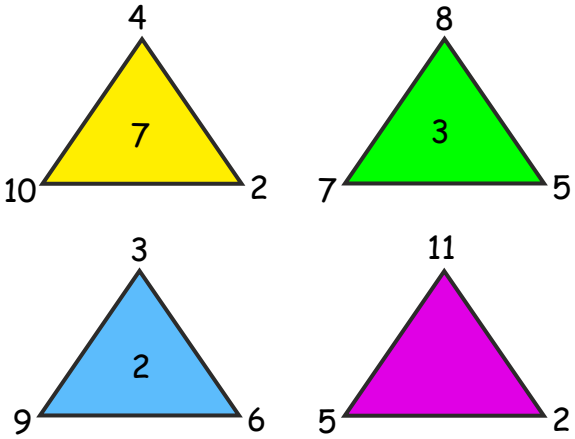

What Number Belongs in the Empty Triangle?

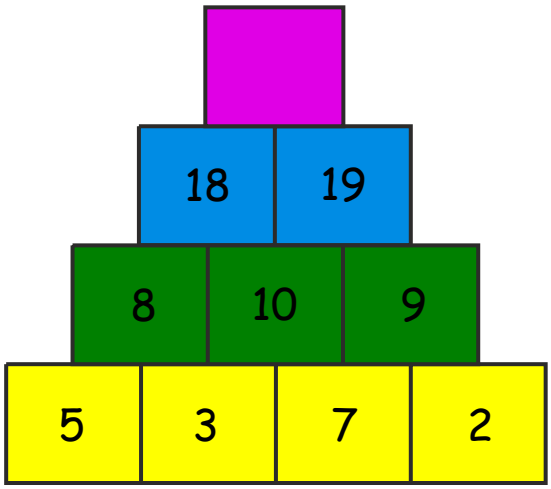

What Number Belongs in the Box
at the Top of the Pyramid?

Copyright 2007 - 2014 www.learn-with-math-games.com All rights reserved.